5 Resistor networks

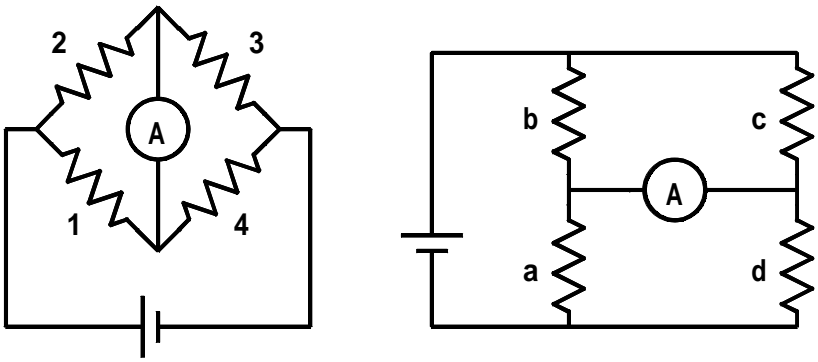

Are these two circuits equivalent?

1. Yes

2. No

3. Yes but subject to conditions.

4. What are the conditions

5 Resistor networks

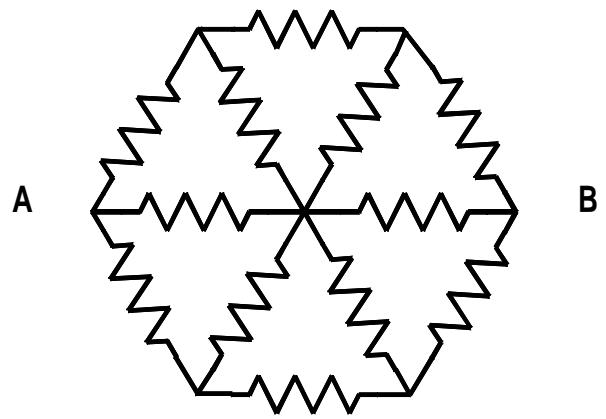

How many lines can be drawn through this circuit which divide the circuit into symmetrical halves?

5 Resistor networks

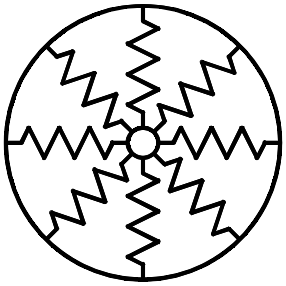

How many lines can be drawn through this circuit which divide the circuit into symmetrical halves?

5 Resistor networks

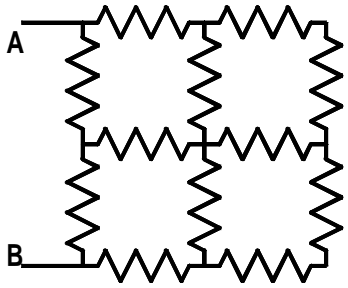

How many lines of symmetry are there in this circuit?

5 Resistor networks

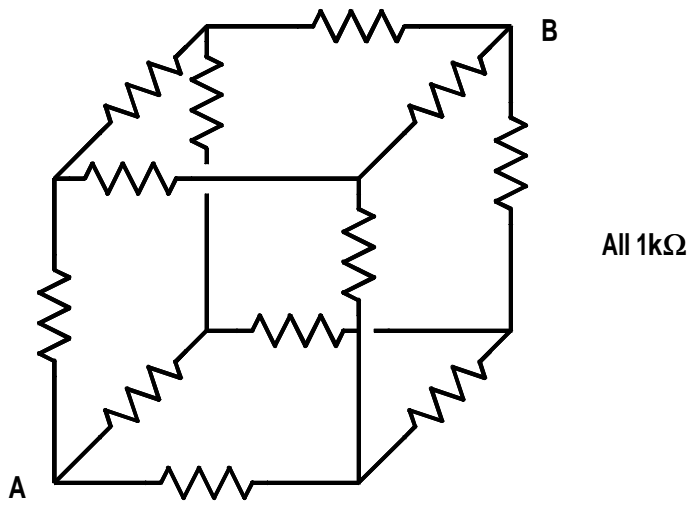

How many planes can be drawn through this circuit which divide the circuit into symmetrical halves?